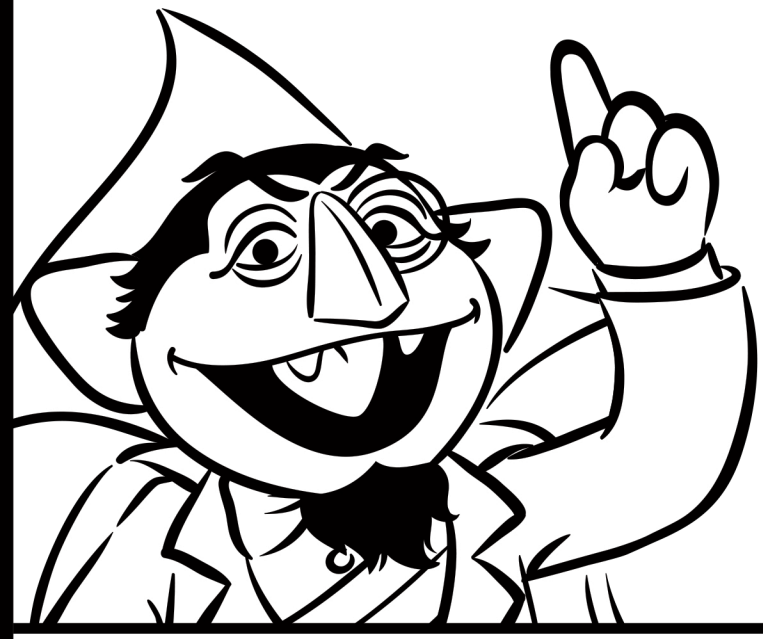

TM/© 2012 Sesame Workshop.

Count the Sides!

Help The Count count the sides and angles of each shape and write the number next to each one.
Name each shape as you go!

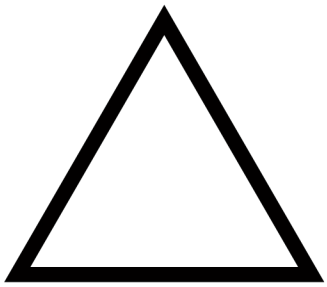

_____

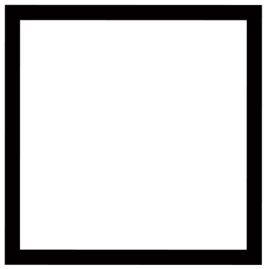

_____

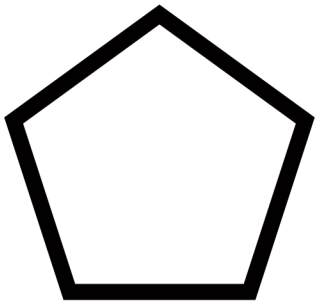

_____

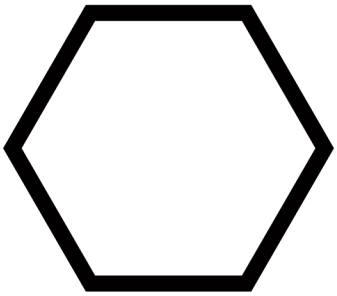

_____

Answers: Triangle, Square, Pentagon, Hexagon